Name _____ Date _____

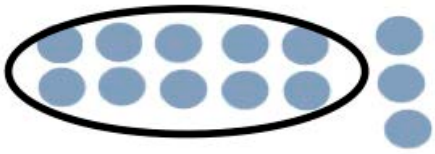

I have 10 ones and 3 ones.

Circle 10 things. Tell how many there are in two parts, 10 ones and some more ones.

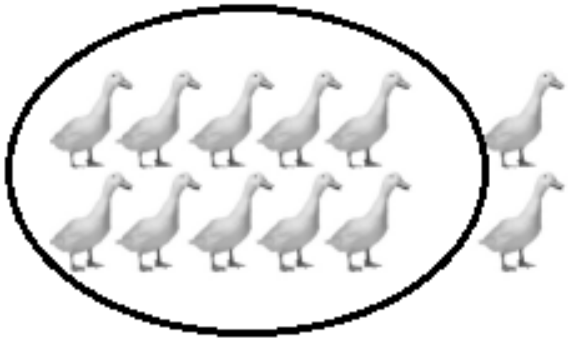

I have 10 ones and 2 ones.

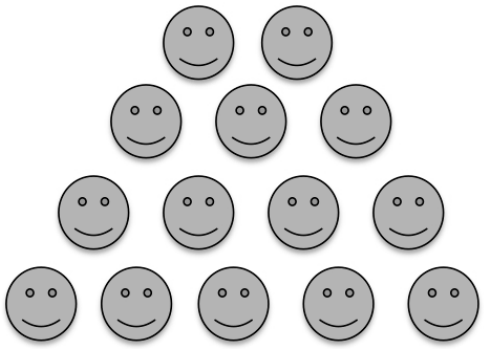

I have 10 ones and ___ ones.

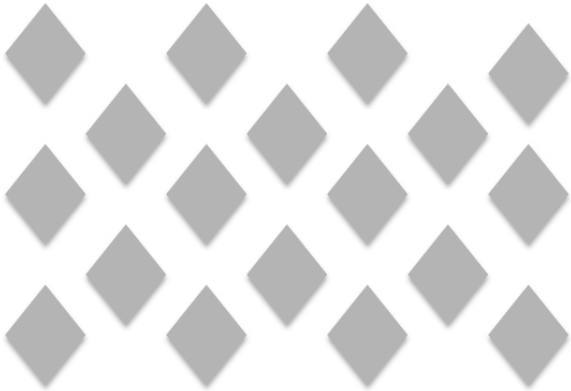

I have ___ ones and ___ ones.

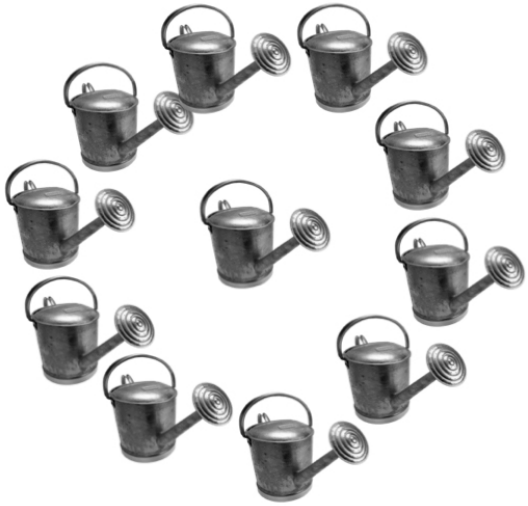

I have ___ ones and ___ ones.

BY-NC-SA This work is licensed under a Creative Commons Attribution-NonCommercial-ShareAlike 3.0 Unported License